3.

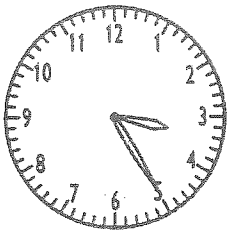

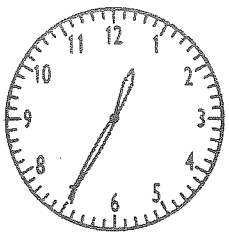

What time is shown on each clock face?
Match the clocks to the correct answers.

6:00

12:35

3:25

8:55

11:00

9:05

12:30

2:20

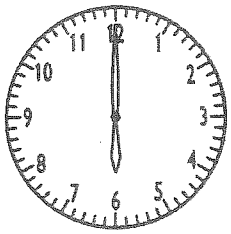

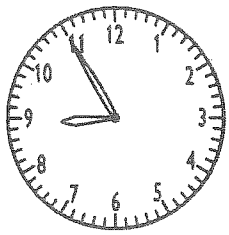

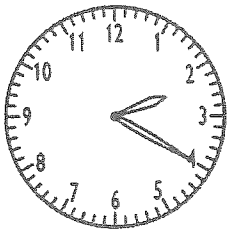

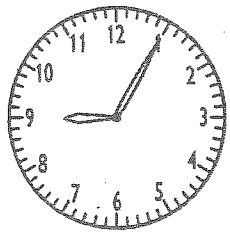

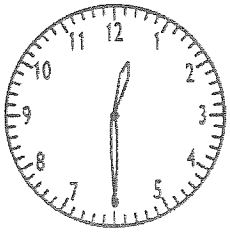

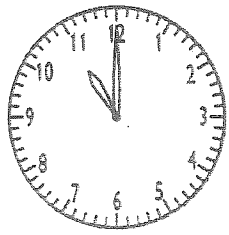